Name:_____ Date:_____

China: Test I — Geography and History 100 points possible

Part I:

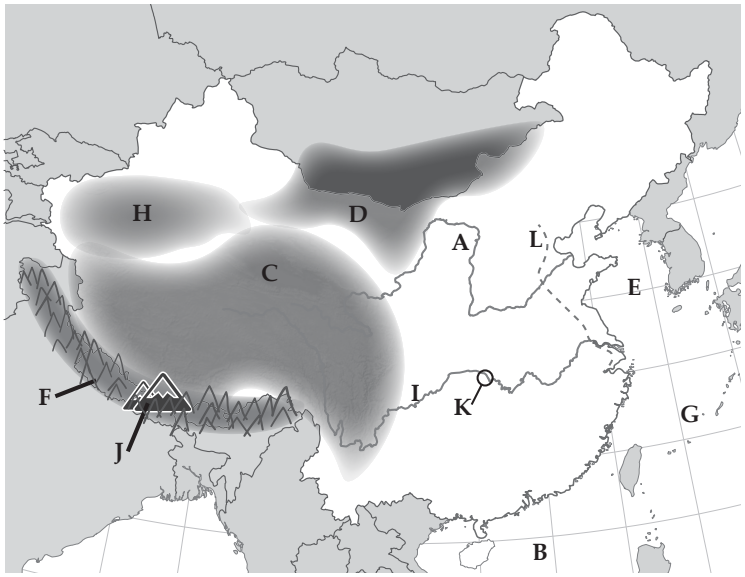

Physical Geography. Write the correct letter in the blank.
1 point each = 12 points

1. _____ East China Sea
2. _____ Gobi Desert
3. _____ Grand Canal
4. _____ Himalayas
5. _____ Mount Everest
6. _____ South China Sea
7. _____ Takla Makan Desert
8. _____ Three Gorges Dam
9. _____ Tibetan Plateau
10. _____ Yangtze River
11. _____ Yellow River
12. _____ Yellow Sea

Part II: Short answer. 2 points each = 6 points

13. _____ The two hemispheres in which China is located.

14. _____

15. _____ China's continent.

Part III:

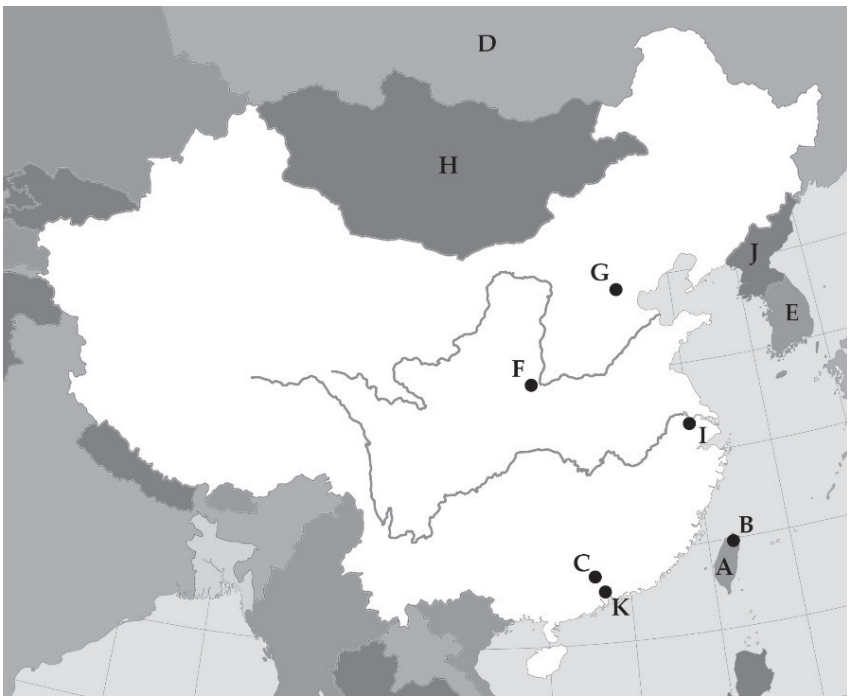

Political geography. Write the correct letter in the blank.
1 point each = 11 points

Countries

16. ____ Mongolia

17. ____ Russia

18. ____ North Korea

19. ____ South Korea

20. ____ Taiwan

Cities

21. ____ Beijing

22. ____ Shanghai

23. ____ Guangzhou

24. ____ Xi'an

25. ____ Hong Kong

26. ____ Taipei

Part IV: Fill in the blanks. You may put more than one word in a blank.
1 point each blank = 8 points

China's official name is the _____.

Sometimes this is abbreviated as the _____. China has a

_____ government. This system of government

is based on the idea that everyone is to _____ and _____ the

_____ that their _____ creates. China's current president is

_____.

Part V: Complete the chart about China's two important inventions.
10 points, see below

Invention 1 point each	Uses 2 points each box	Changed the world because... 2 points each box

Part VI: Religion in China. 1 point each selection or blank = 6 points

27. The Sanjiao (three teachings) include which religions? Circle three:

Buddhism Christianity Confucianism Daoism Islam

28. Write the religion next to its founder.

a. Confucius _____

b. Lao-Tzu _____

c. Siddhartha Gautama _____

Part VII: Write one sentence about each person, explaining why he/she is important in China's history. 5 points each = 20 points

29. Qin Shihuang

30. Kubla Khan

32. Marco Polo

33. Zheng He

Part VIII: Terms 3 points each = 6 points

34. What is a dynasty?

_____

_____

_____

35. What is isolationism?

_____

_____

_____

Part IX: The Ming Dynasty

List three building projects of the Ming Dynasty. 2 points each = 6 points

36. _____

37. _____

38. _____

Write a paragraph about one of the Ming Dynasty projects listed on the previous page. Include a detailed description of the project, what motivated the Ming ruler(s) to build it, why it was important, what it shows us about the Ming Dynasty, and what happened to the project.

15 points. See rubric below.

PARAGRAPH RUBRIC

Topic sentence naming building project	1 pt	
Detailed description of chosen project	5 pt	
Motivation/reason for building	3 pt	
Project's importance (What impact did the project have on China?)	2 pt	
Explanation/Analysis (What does the project tell us about Ming China?)	3 pt	
What happened to the project, possibly a "today" statement	1pt	
TOTAL	15 pt	