Name:_____ Date:_____

Japan, Korea, and Southeast Asia: Test II 110 points possible

Part I: Match the terms and definitions. 1 point each = 25 points

1.	_____	the predominant religion of Southeast Asia	a. archipelago
2.	_____	the rim of the Pacific Plate	b. kimchi
3.	_____	an ethnic people group in Southeast Asia known for sewing story cloths to record their history	c. Buddhism
4.	_____	Japanese warriors	d. region
5.	_____	a buffer zone between nations where no fighting is allowed	e. Ring of Fire
6.	_____	an alphabet created for the Korean language by King Sejong the Great	f. Siddhartha Gautama
7.	_____	the founder of Buddhism	g. hangul
8.	_____	pickled cabbage, a traditional Korean food	h. peninsula
9.	_____	a part of the earth that has common characteristics	i. hanbok
10.	_____	A piece of land almost surrounded by water	j. Hmong
11.	_____	pieces of the earth's crust that fit together to cover the earth	k. tectonic plate
12.	_____	traditional Korean clothing	l. samurai
13.	_____	a product or service that has value and can be traded or sold	m. demilitarized zone
14.	_____	the largest religious monument in the world located in Cambodia	n. Angkor Wat
15.	_____	A large group or chain of islands	o. commodity

Part II: Write about it. 38 points

Choose eight countries and write one to two detail-rich sentences that have distinctive information (historical event, person, landmark, or characteristic) about each country. 2 points per country = 16 points

1. _____

2. _____

3. _____

4. _____

5. _____

6. _____

7. _____

8. _____

Write a sentence about the people below. Include where they went and what they did. 2 points per sentence = 14 points

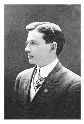

1. William Merrell Vories

_____

_____

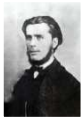

2. Robert Jermain Thomas

_____

_____

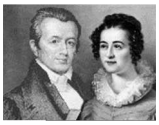

3. Adoniram and Ann Judson

_____

_____

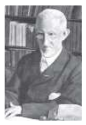

4. Pieter Jansz

_____

_____

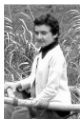

5. Elinor Young

_____

_____

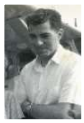

6. Don Richardson

_____

_____

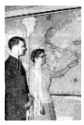

Complete this sentence. 2 points

Mennonites went to Vietnam during _____ to

_____

Write three to four sentences about Buddhism in Southeast Asia. Include how it started and what Buddhists believe. 8 points

Write three to four sentences about the Spice Trade. Include how and why Southeast Asia was involved. 8 points

Part II: Geography 47 points

Follow these instructions to complete the poster portion of the test. Put a check mark in the box after completing the item.

Map on Page 7 42 points

- ☐ Label each of the eleven countries with capital stars. 1 point each = 11 points
- ☐ Label the capitals of each of the countries. 1 point each = 13 points
- ☐ Label the island-nation in Southeast Asia. 1 point
- ☐ Label thirteen bodies of water. (See the dotted lines on the map.) 1 point each = 13 points
- ☐ Label the highest mountain in Japan and Korea. 1 point each = 2 points
- ☐ Circle the mainland countries of Southeast Asia with a brown colored pencil. 1 point
- ☐ Circle the maritime countries of Southeast Asia with blue colored pencil. 1 point
- ☐ Circle an archipelago with a green colored pencil. 1 point
- ☐ Trace around a peninsula with an orange colored pencil. 1 point

Map on Page 8 5 points

- ☐ Use a red colored pencil to lightly shade in the area where most of the world's earthquakes and volcanoes take place. 1 point
- ☐ Label the shaded area. 1 point
- ☐ Label the plate that is surrounded by the shaded area. 1 point

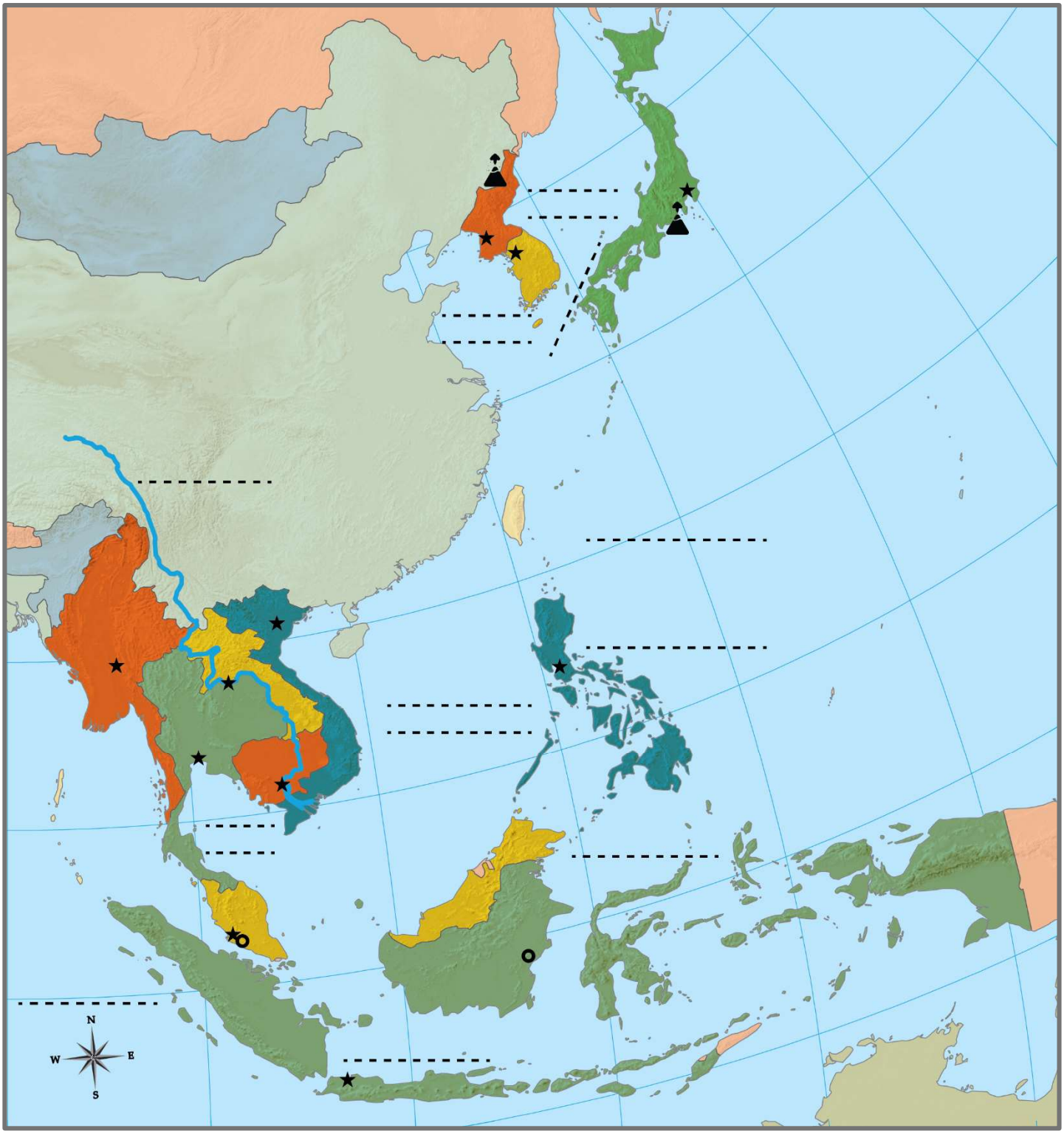

- ☐ Complete the fact sentence. 2 points

N
W
E
S

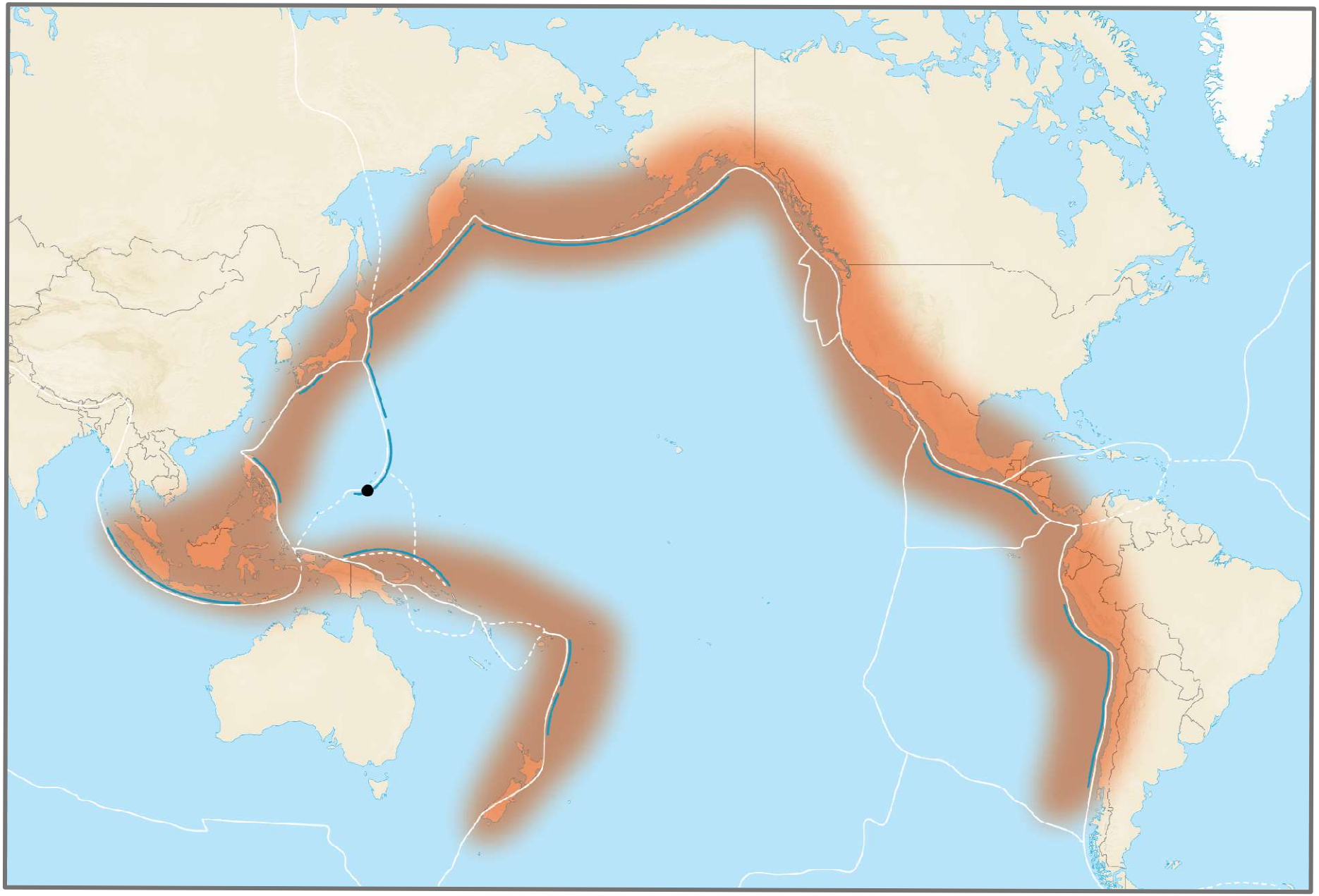

_____ of the world's volcanoes and _____ of the world's earthquakes occur in the _____ ____ _____.